PICTURE IT

Greater or Less Than

K
Kindergarten

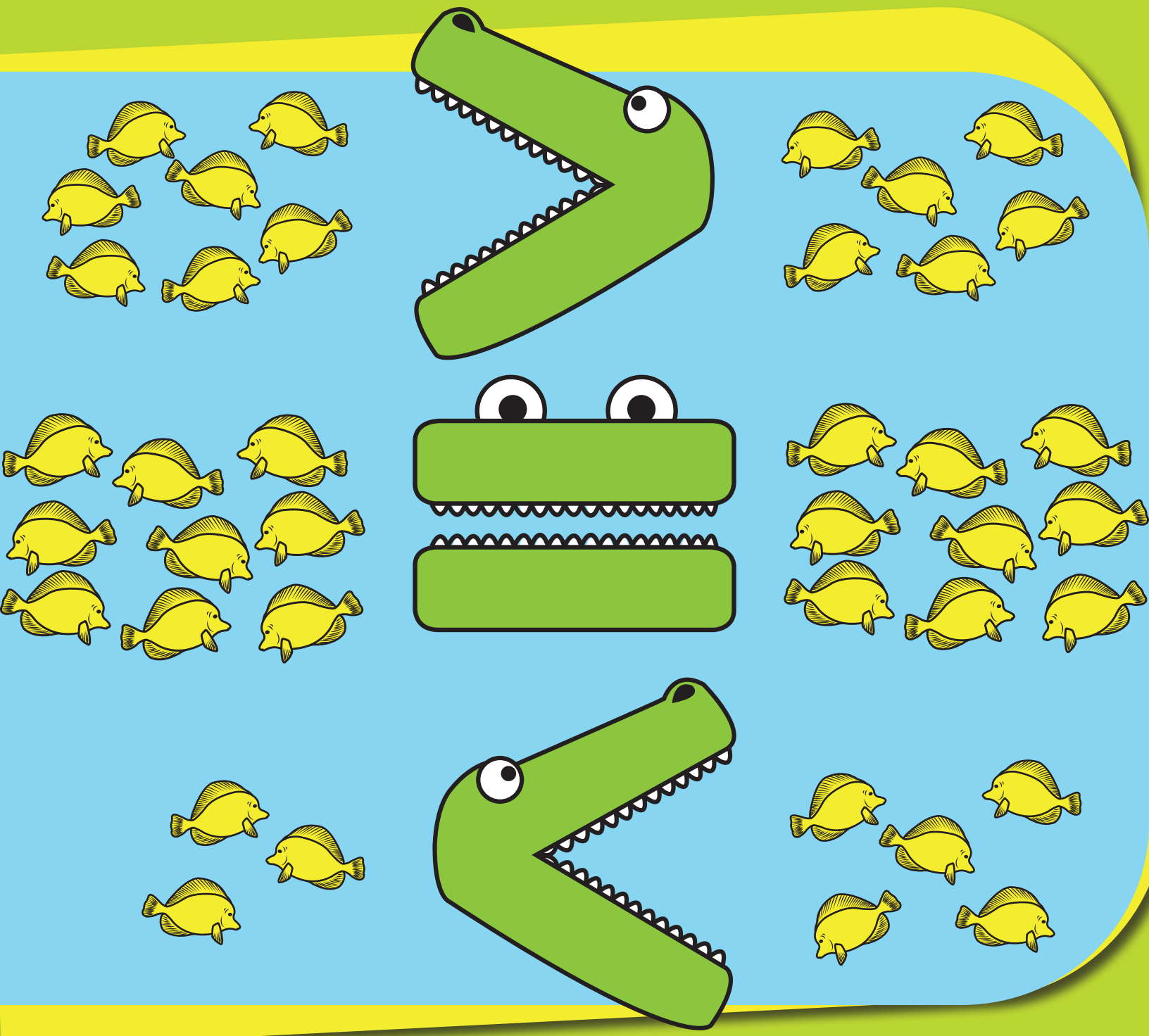

education.com

Table of Contents

Picture It: Greater Than or Less Than

Crawfish Boil: Which Has More?
Gumbo: Which has Less?
Jambalaya: Which has Equal Amounts?
Domino Dash
Fantastic Frogs
Comparing Counters
Comparing Numbers: Bayou Animals
More Bayou Animals: Comparing Numbers
Alex the Hungry Alligator
Alex the Alligator Cards
Fish in the Tank: Alex the Alligator
More Fish in the Tank with Alex the Alligator
Greater Gator
Greater Gator 2
Count the Crawfish: Greater Than or Less Than?
Count the Slices: Greater Than or Less Than?
Fireflies: Counting and Comparing
Praying Mantises: Counting and Comparing Numbers
Butterflies: Comparing Numbers

Certificate of Completion

Want more resources? Join Education.com Plus to save time and money.
http://www.education.com/education-plus/

Copyright © 2016 Education.com. All Rights Reserved

Crawfish Boil: Which has More?

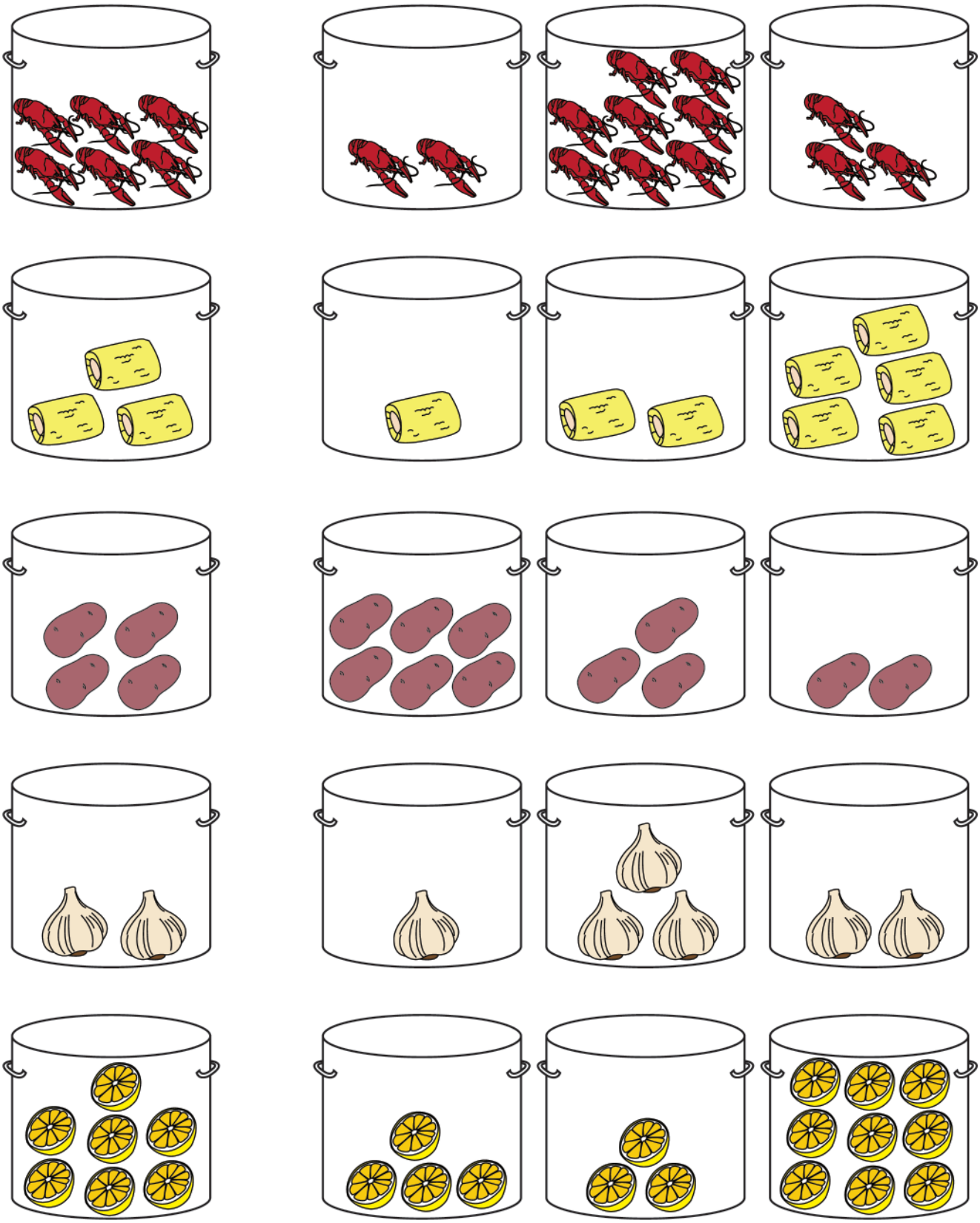

Somebody is making a crawfish boil! Count the total number of ingredients in the pot on the left. Now, count the number of ingredients in the pots on the right, and circle the pot that has more ingredients than the pot on the left.

education.com

Copyright © 2014 Education.com LLC All Rights Reserved
More worksheets at www.education.com/worksheets

Gumbo: Which has Less?

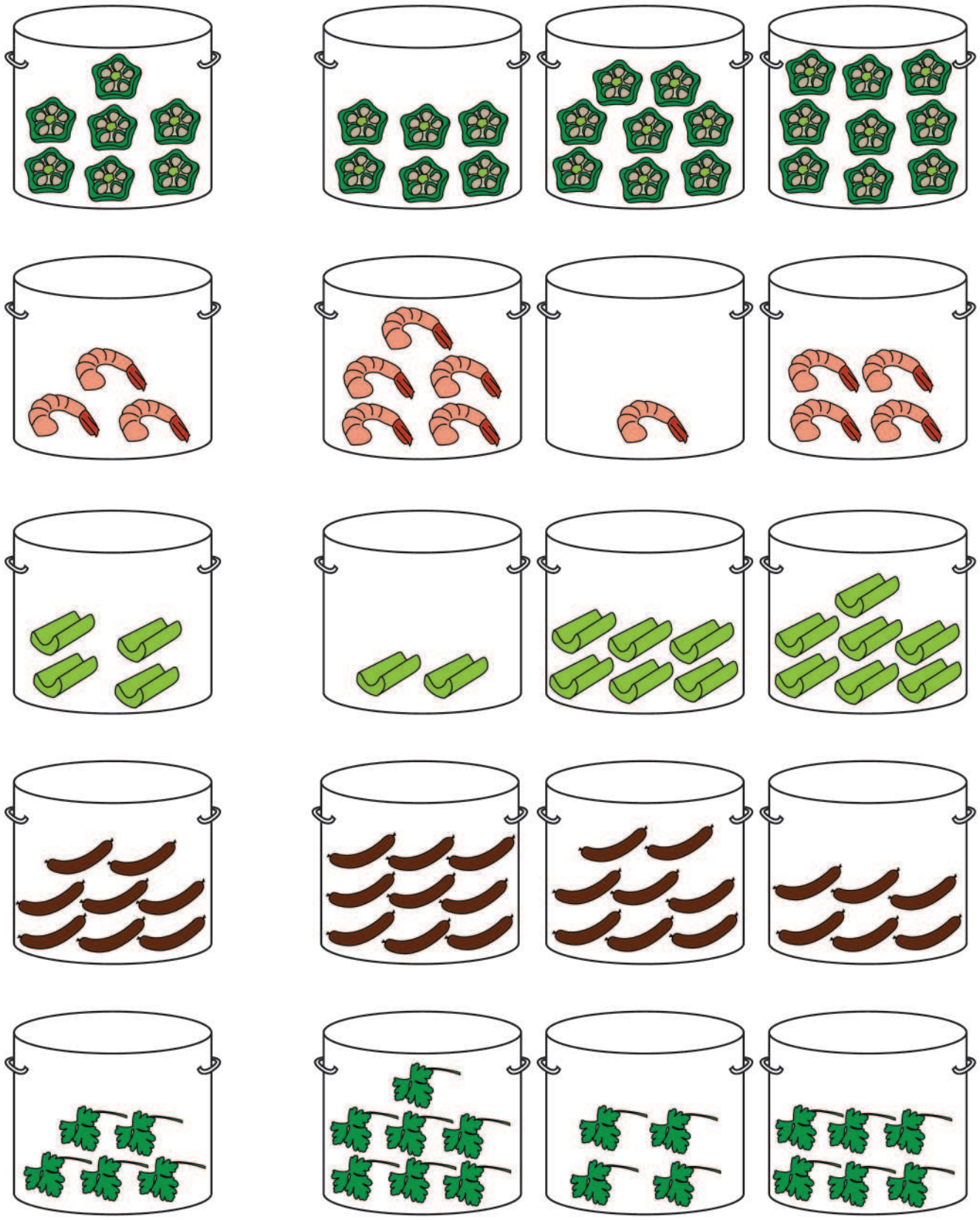

Somebody is making gumbo! Count the total number of ingredients in the pot on the left. Now, count the number of ingredients in the pots on the right, and circle the pot that has fewer ingredients than the pot on the left.

education.com

Copyright © 2014 Education.com LLC All Rights Reserved
More worksheets at www.education.com/worksheets

Jambalaya: Which has Equal Amounts?

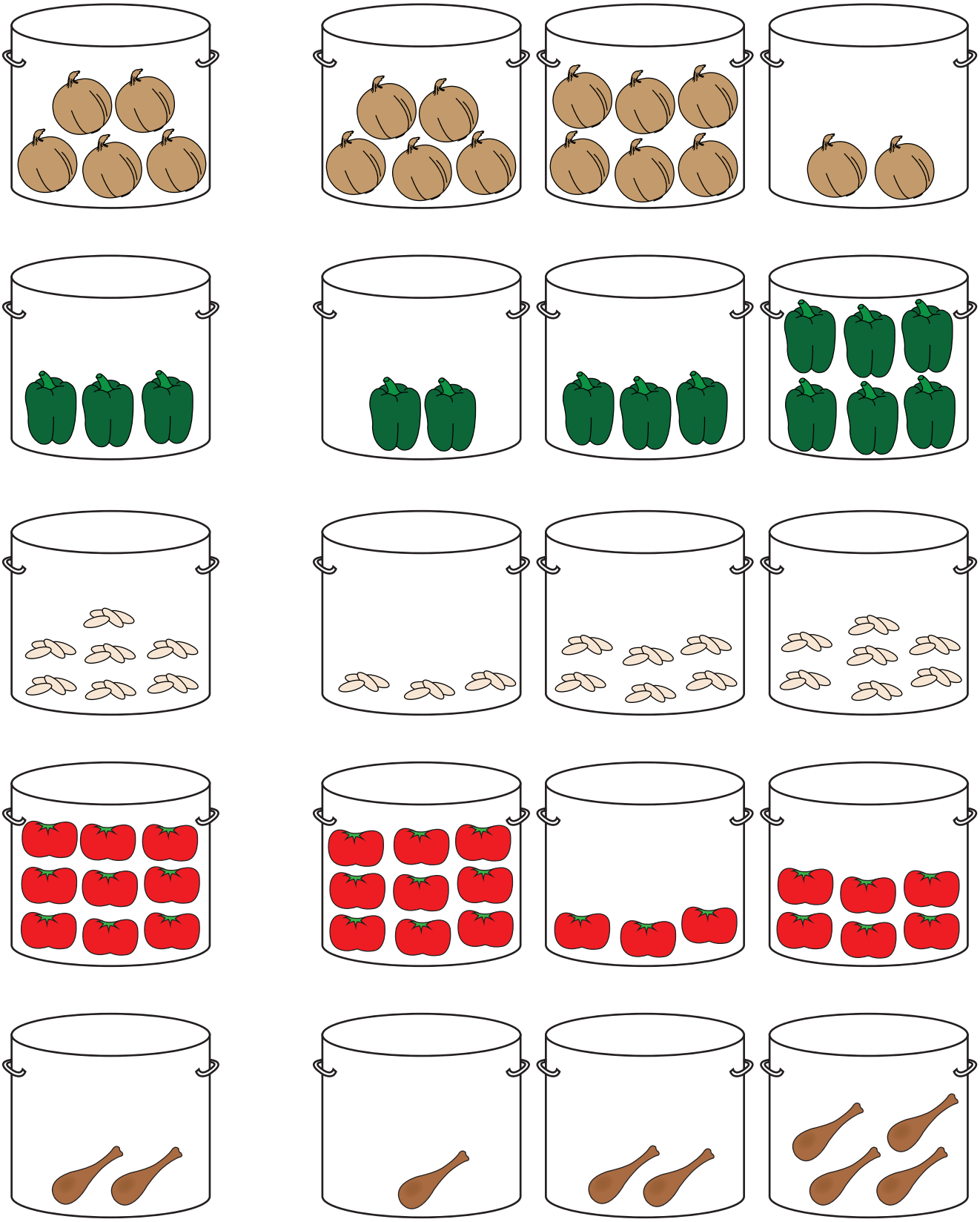

Somebody is making jambalaya! Count the total number of ingredients in the pot on the left. Now, count the number of ingredients in the pots on the right, and circle the pot that has the same number of ingredients as the pot on the left.

education.com

Copyright © 2014 Education.com LLC All Rights Reserved
More worksheets at www.education.com/worksheets

Domino Dash

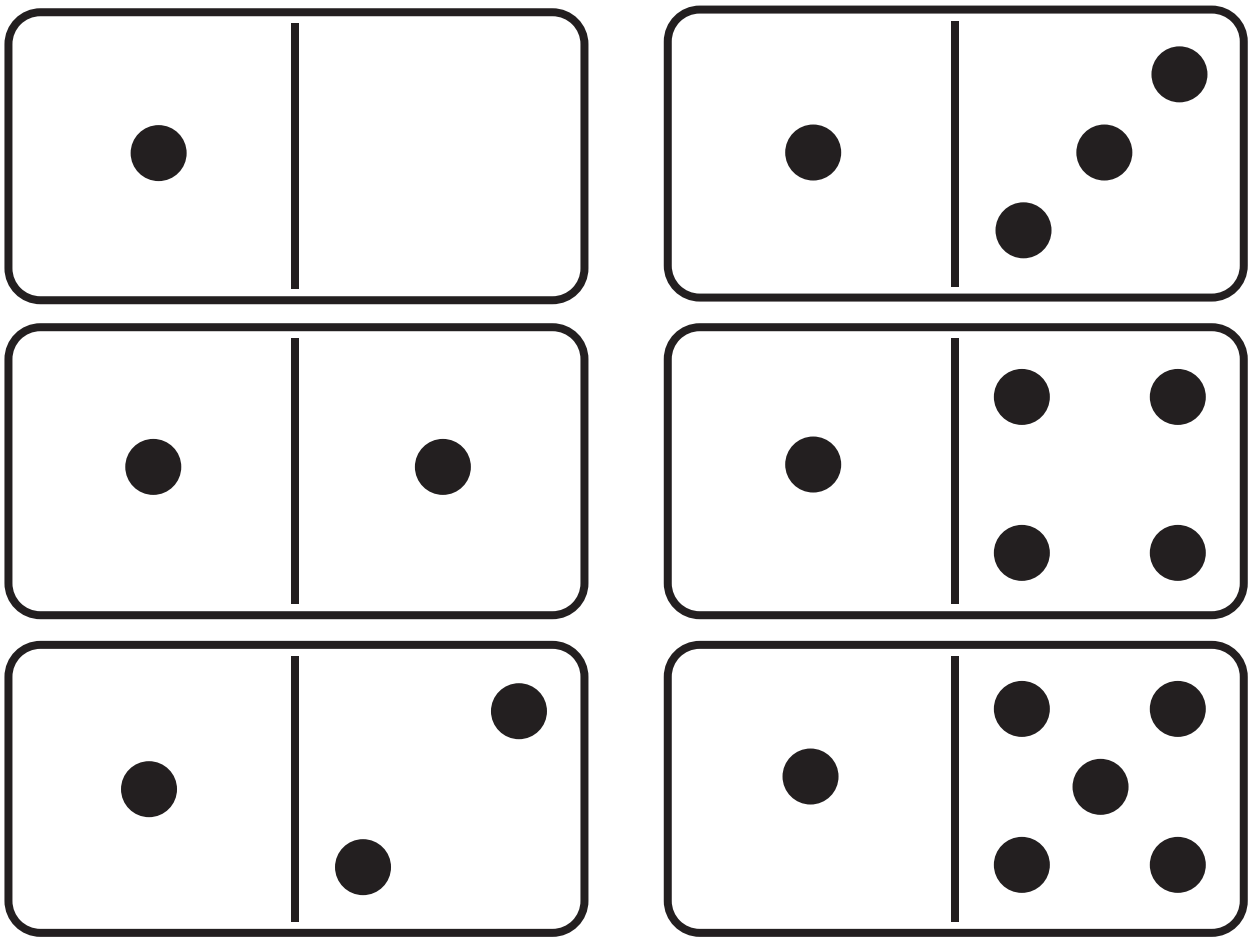

Number of Players: 2
Materials
- 1 set of dominos
- Scissors

Preparation
An adult will cut out the domino cards, shuffle them numerous times to make sure they are adequately mixed together, and place them in a stack with all cards face down.

How to Play

1. Player 1 will take the domino card that is at the top of the stack, place it face up, and find the total number of dots on the card.
2. Player 2 will complete Step 1.
3. The player with the bigger total takes both domino cards and keeps them in a stack next to him. If Player 1 and Player 2 pick dominoes with the same value, then they both keep their domino cards.
4. When all the domino cards have been used, players count their domino cards. The player with the most cards wins the game.

education.com

Copyright © 2014 Education.com LLC All Rights Reserved
More worksheets at www.education.com/worksheets

Domino Dash

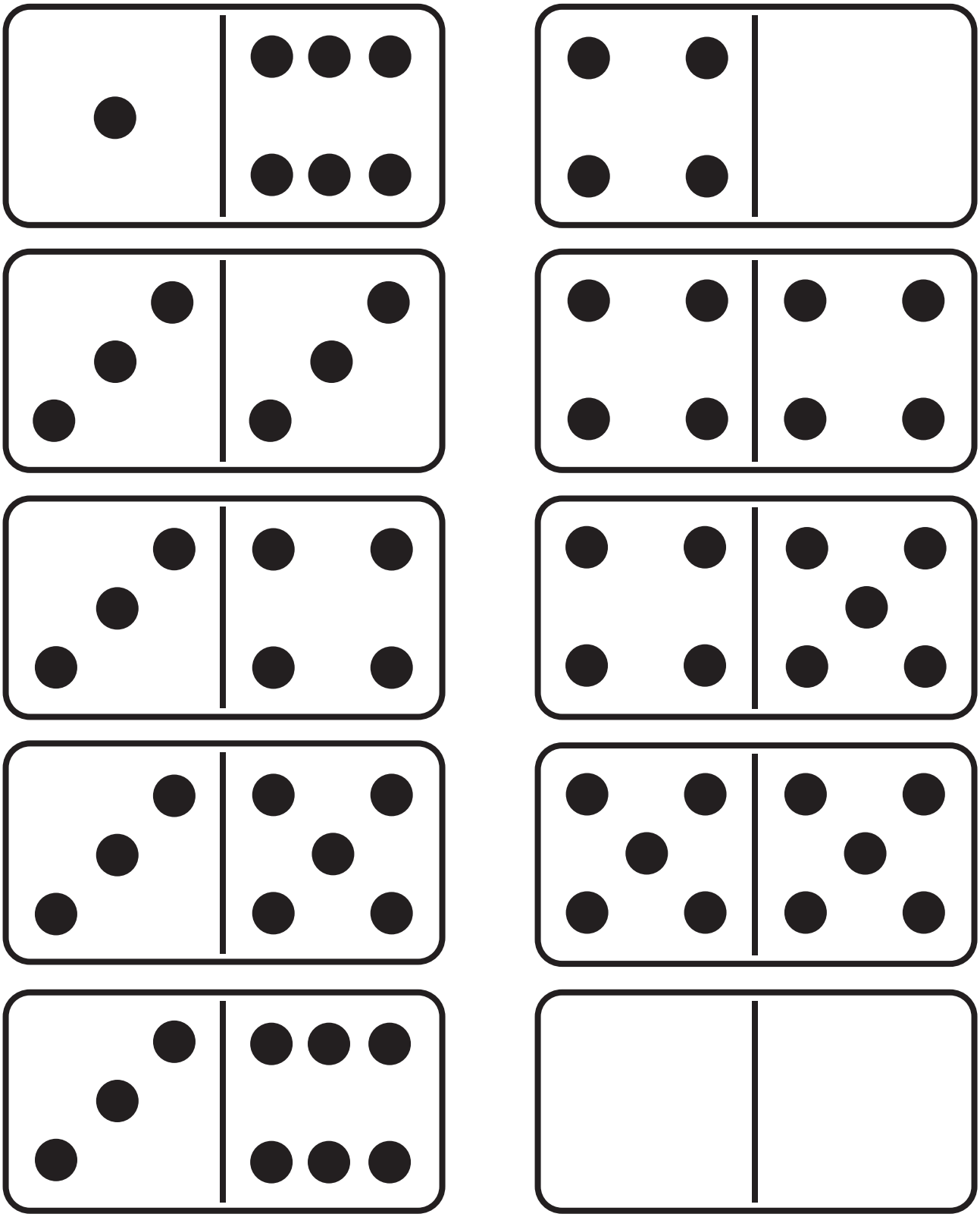

education.com

Copyright © 2014 Education.com LLC All Rights Reserved
More worksheets at www.education.com/worksheets

Fantastic Frogs

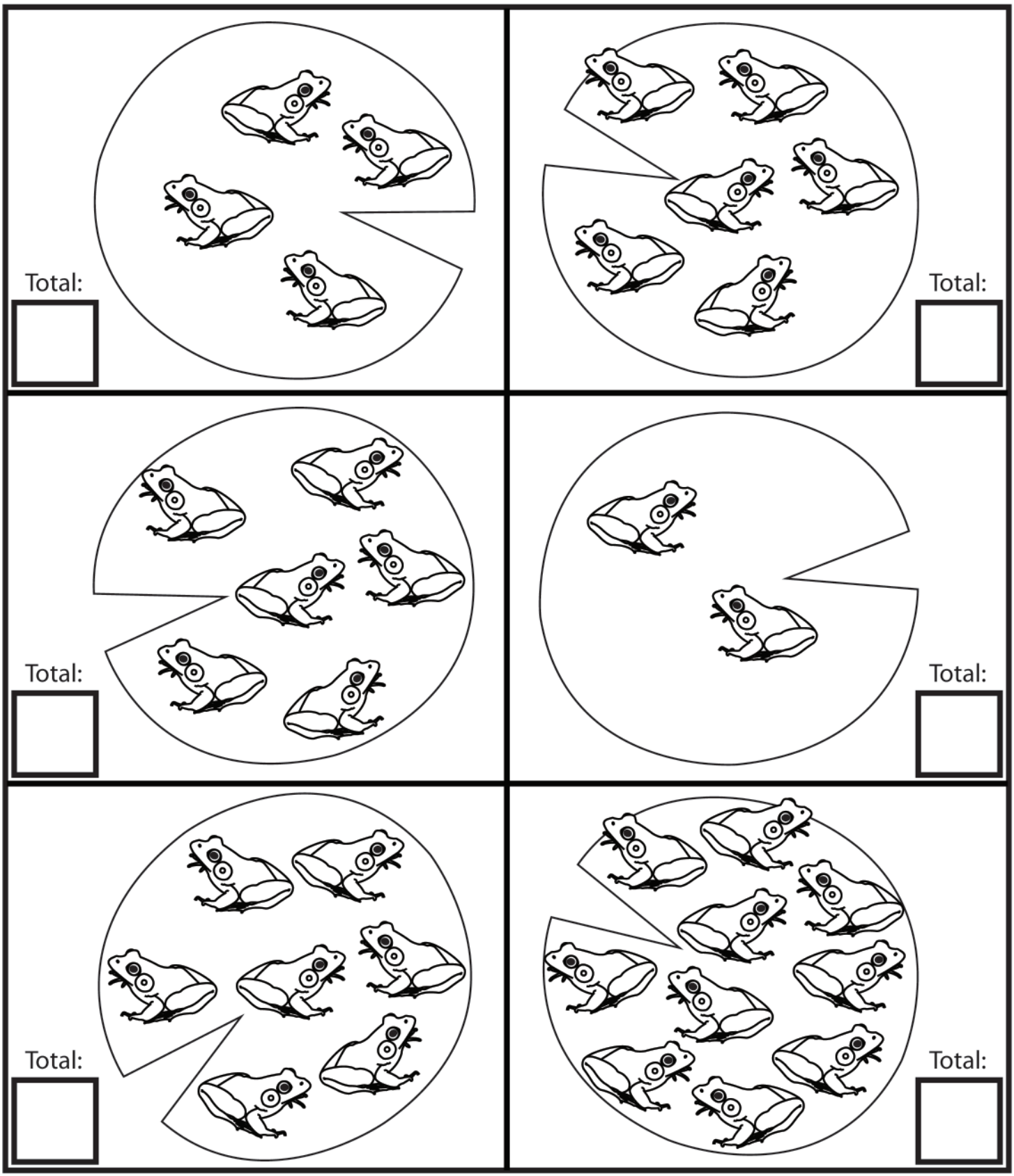

Count the frogs on each lily pad. Then, write the total number in the box below each lily pad. Color the lily pad that has more frogs.

education.com

Copyright © 2014 Education.com LLC All Rights Reserved
More worksheets at www.education.com/worksheets

Comparing Counters

Number of Players: 1
Materials
- One set of at least 20 counters (preferably the same color)
- Comparing Counters game board
- One dice

How to Play
1. Roll the dice. Make a group of counters that is greater than the number that you rolled.
2. Make a group of counters that is less than the number that you rolled.
3. Make a group of counters that is equal to the number that you rolled.
4. Once you have filled up each column, remove your counters, and play again.

Comparing Counters Gameboard		
Greater	Less	Equal

education.com

Copyright © 2014 Education.com LLC All Rights Reserved
More worksheets at www.education.com/worksheets

Comparing Numbers

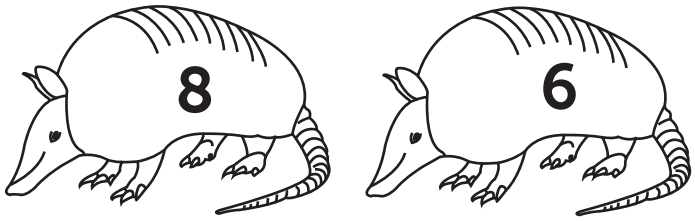

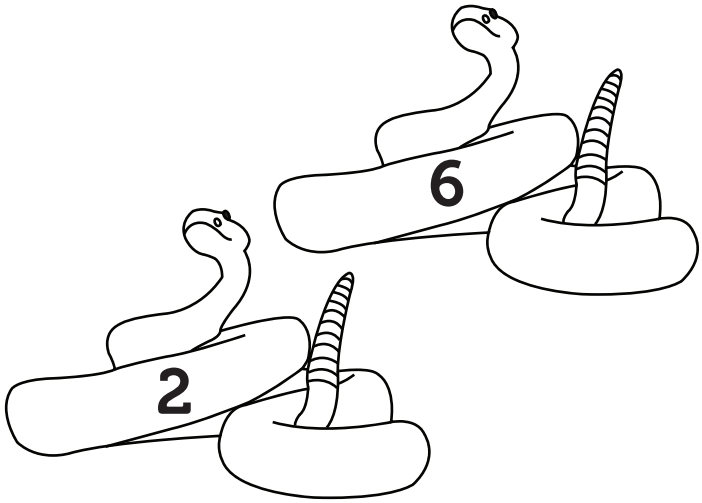

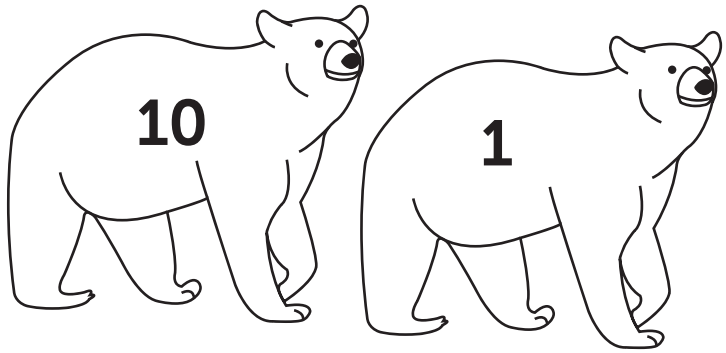

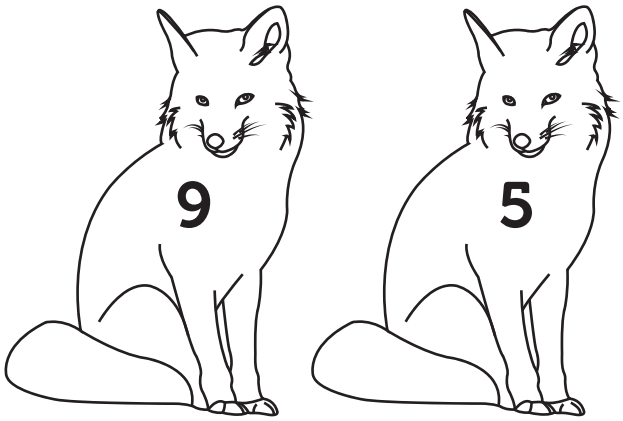

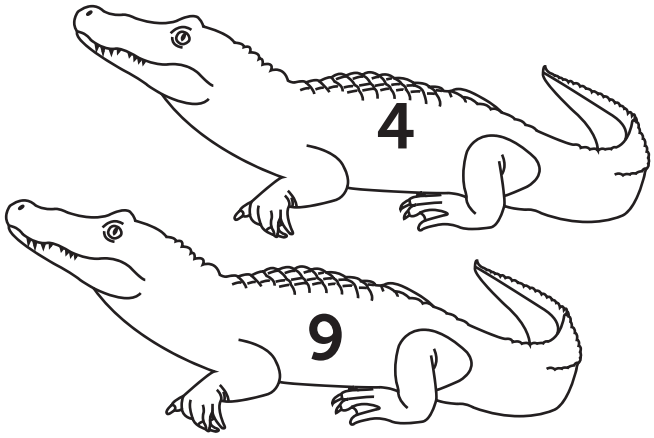

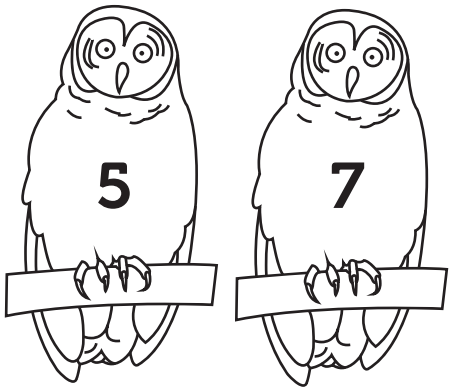

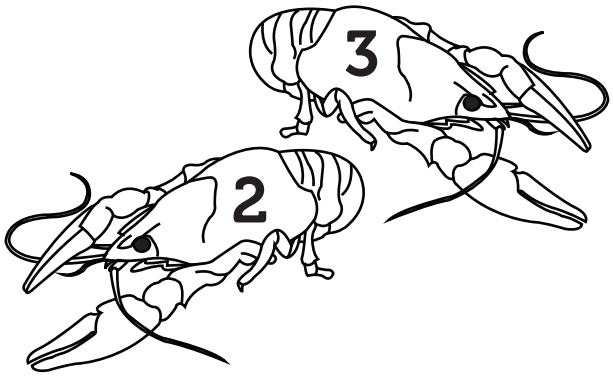

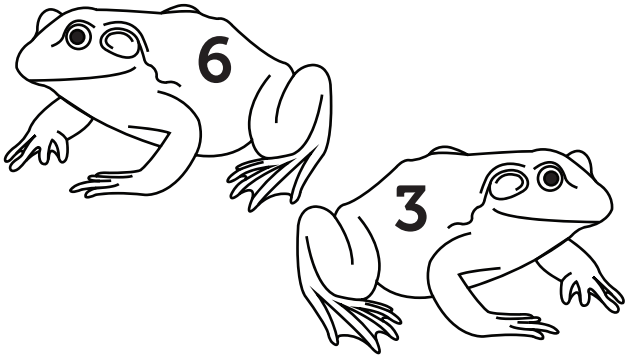

Compare these bayou animals. Then, color the one with the higher number.

education.com

Copyright © 2014 Education.com LLC All Rights Reserved
More worksheets at www.education.com/worksheets

Comparing Numbers

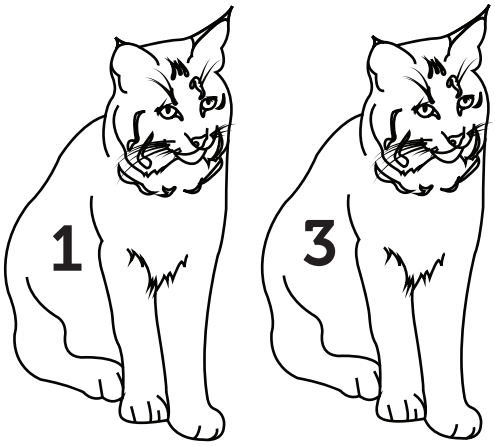

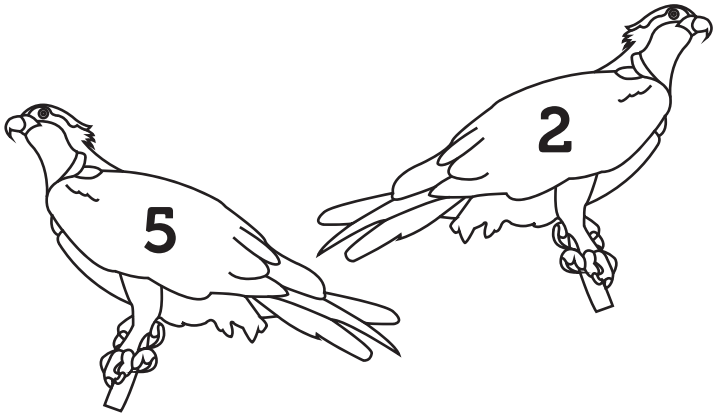

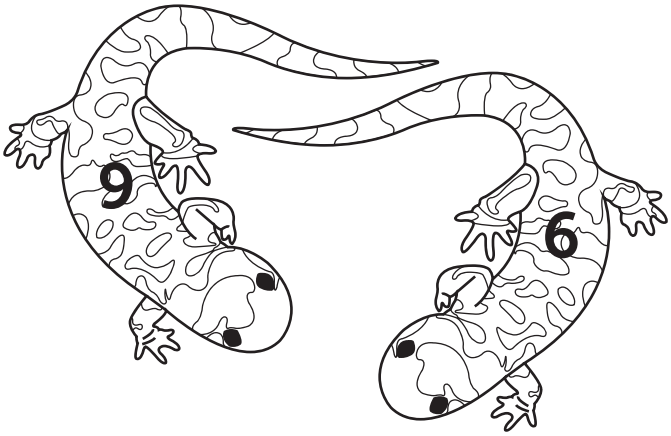

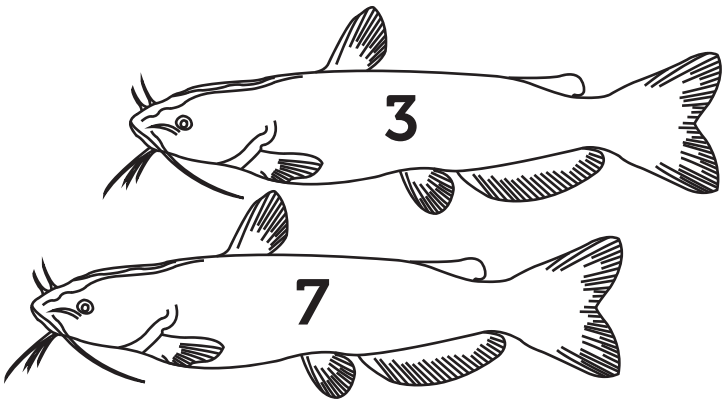

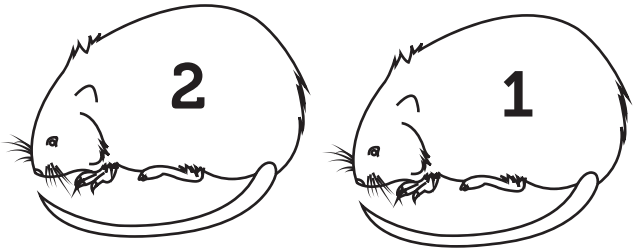

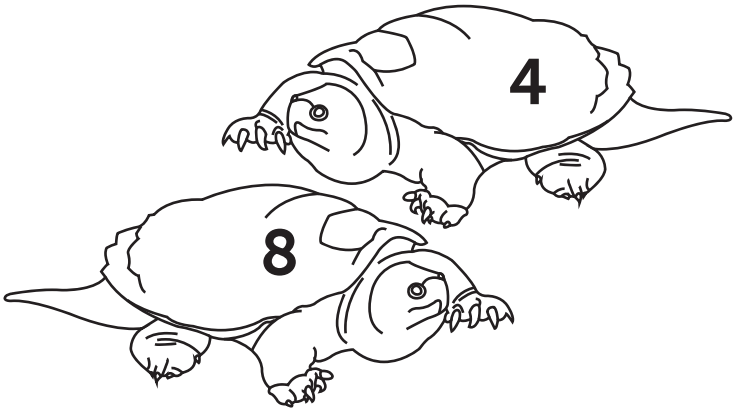

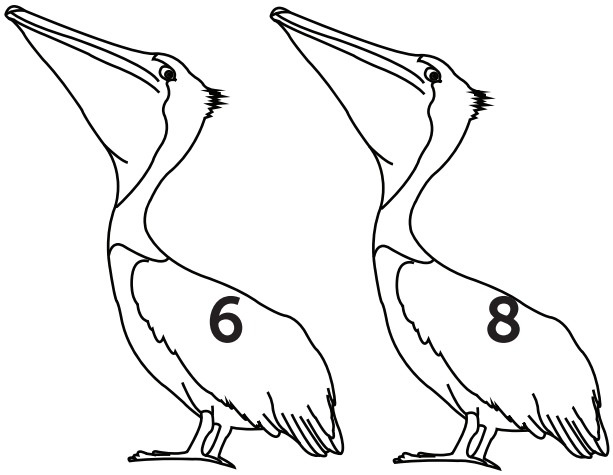

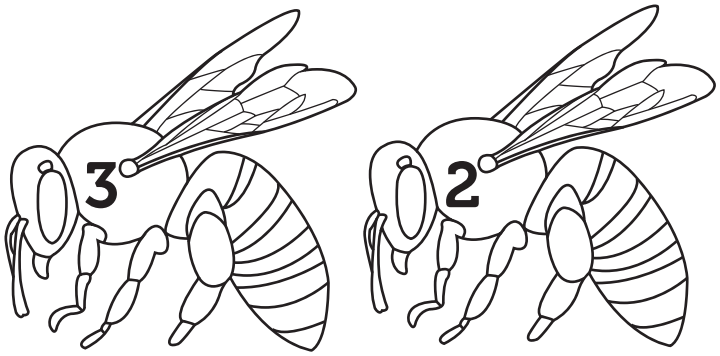

Compare these bayou animals. Then, color the one with the higher number.

education.com

Copyright © 2014 Education.com LLC All Rights Reserved
More worksheets at www.education.com/worksheets

Alex the Hungry Alligator

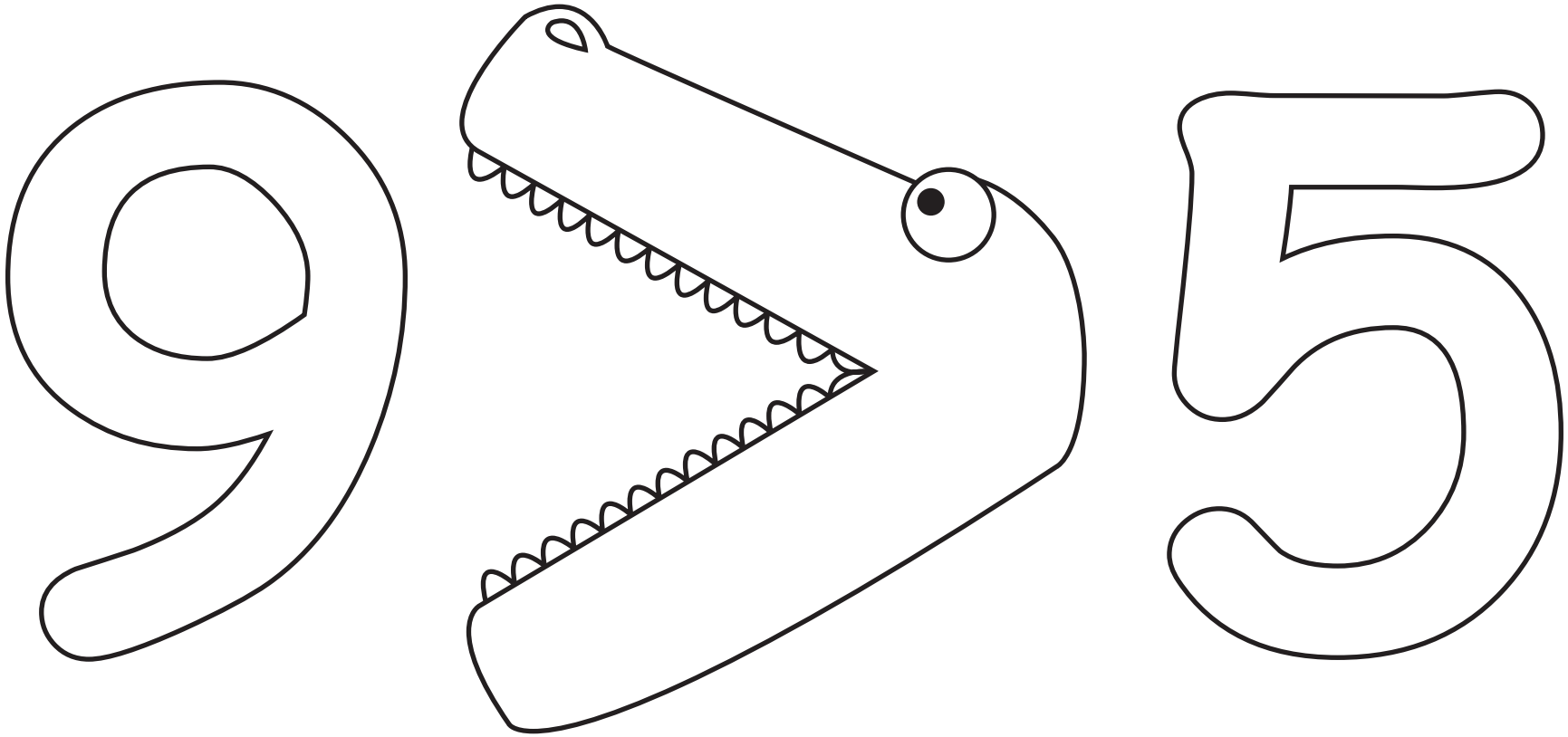

Alex the Alligator eats numbers for every meal and snack,
And when he finds the biggest number, he quickly will attack;

For when he's on the hunt for sweet and tasty treats,
It is only the bigger number that this hungry gator eats.

education.com

Copyright © 2014 Education.com LLC All Rights Reserved
More worksheets at www.education.com/worksheets

Alex the Alligator Cards

Cut out these three cards, and use them to help you answer the questions in the *Alex the Alligator* activities. Remember, Alex the Alligator loves to eat big numbers, so you will see that his mouth always opens toward the bigger number.

Greater Than

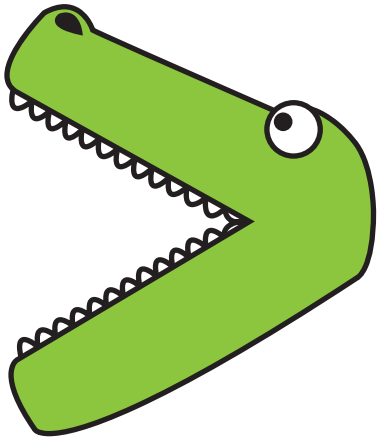

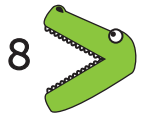

8 is greater than 3

Less Than

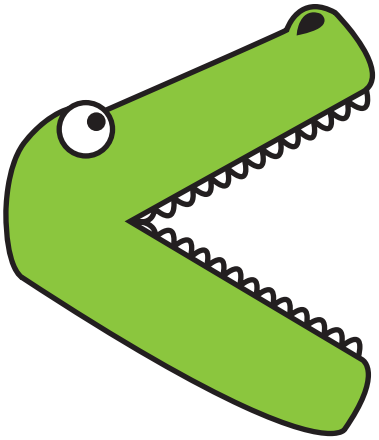

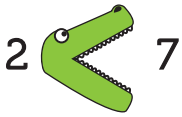

2 is less than 7

Equal To

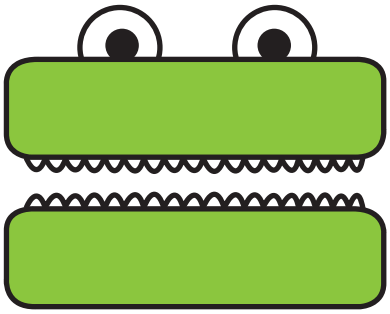

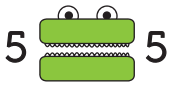

5 is equal to 5

education.com

Copyright © 2014 Education.com LLC All Rights Reserved
More worksheets at www.education.com/worksheets

Alex the Alligator

Cut out the greater than, less than, and equal to alligators at the bottom of the page. Then, glue or tape one symbol on each blank line to compare the number of fish in each fish tank.

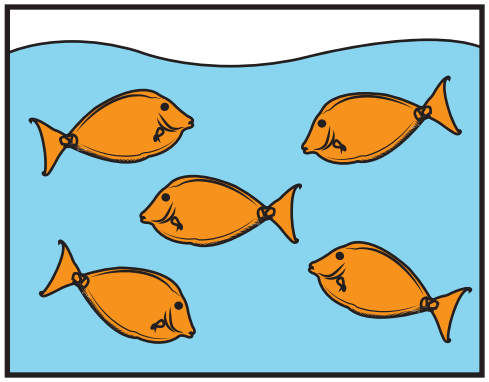

_____

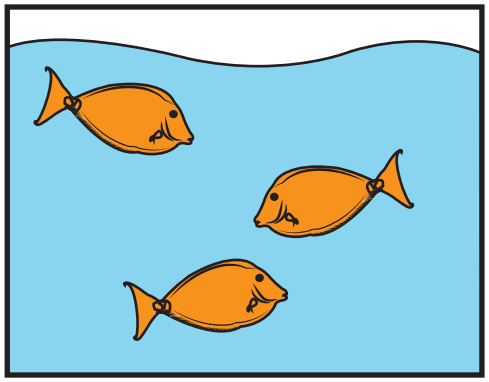

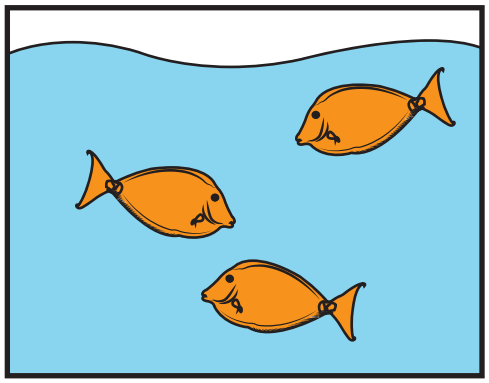

_____

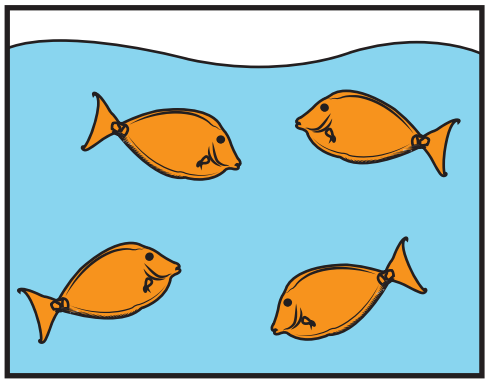

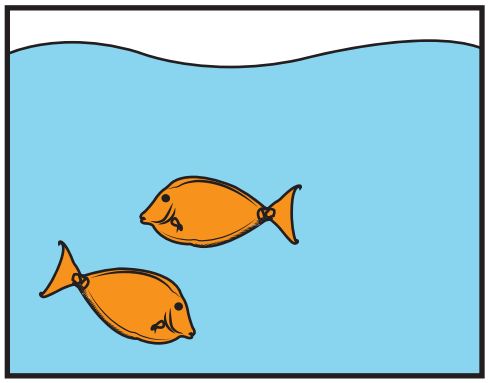

_____

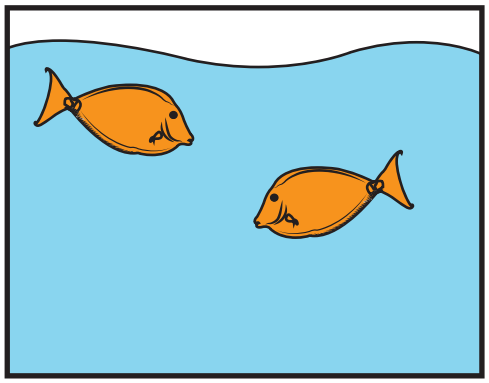

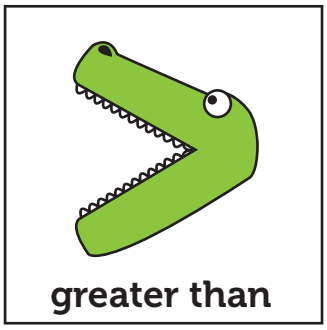

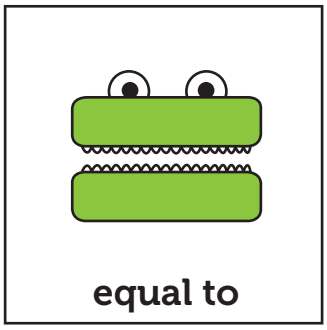

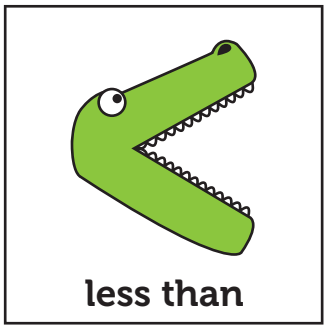

education.com

Copyright © 2014 Education.com LLC All Rights Reserved
More worksheets at www.education.com/worksheets

Alex the Alligator

Cut out the greater than, less than, and equal to alligators at the bottom of the page. Then, glue or tape one symbol on each blank line to compare the number of fish in each fish tank.

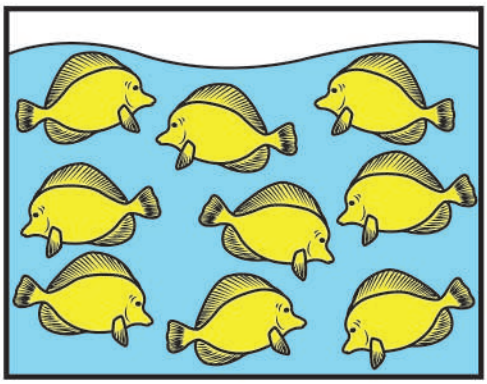

_____

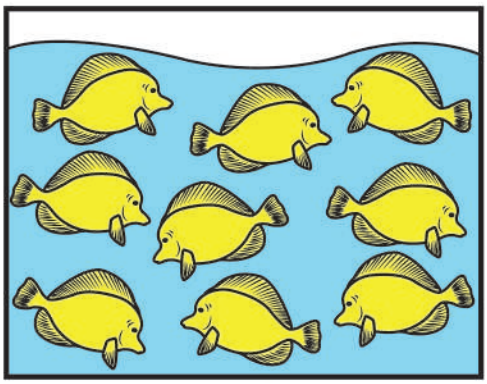

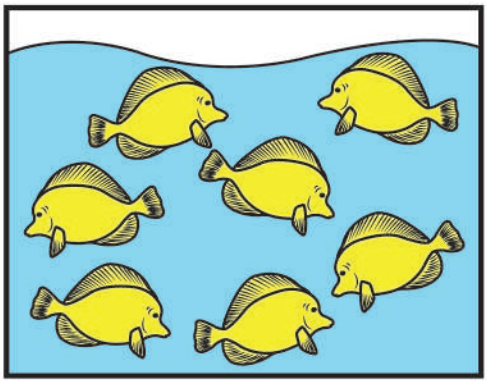

_____

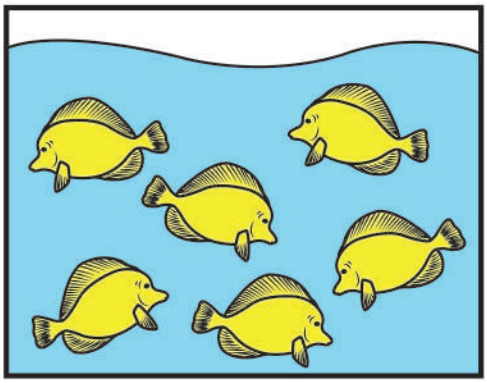

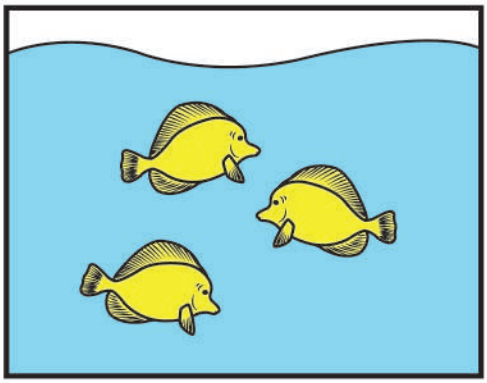

_____

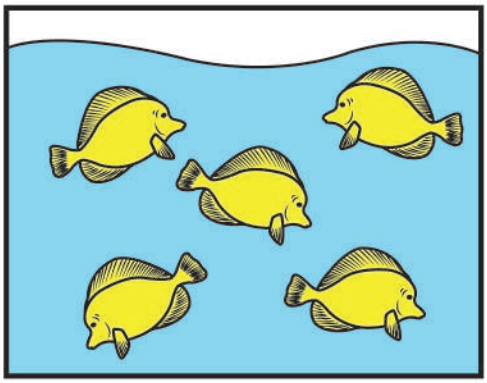

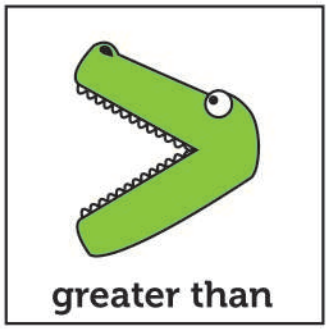

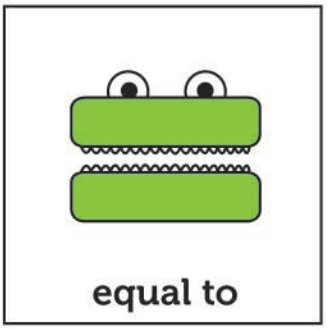

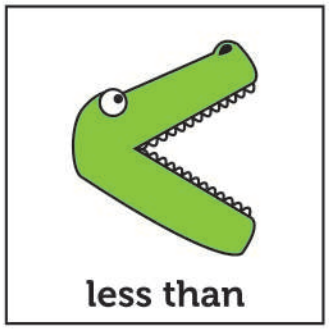

education.com

Copyright © 2014 Education.com LLC All Rights Reserved
More worksheets at www.education.com/worksheets

Greater Gator

Circle the alligator to show whether the first number is greater than or less than the second number.

7	> <	4
9	> <	3
1	> <	4
6	> <	5
3	> <	10

education.com

Copyright © 2014 Education.com LLC All Rights Reserved
More worksheets at www.education.com/worksheets

Greater Gator

Circle the alligator to show whether the first number is greater than or less than the second number.

3	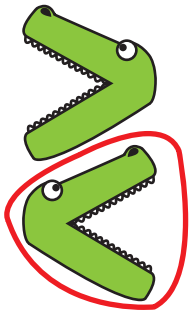	6
8	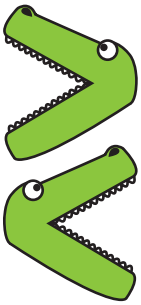	7
5	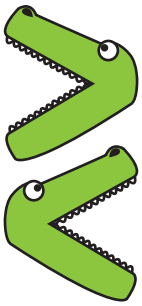	4
2	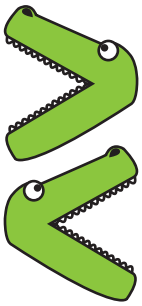	5
8	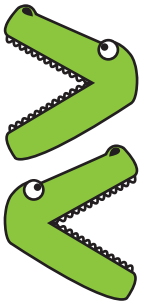	10

education.com

Copyright © 2014 Education.com LLC All Rights Reserved
More worksheets at www.education.com/worksheets

Count the Crawfish

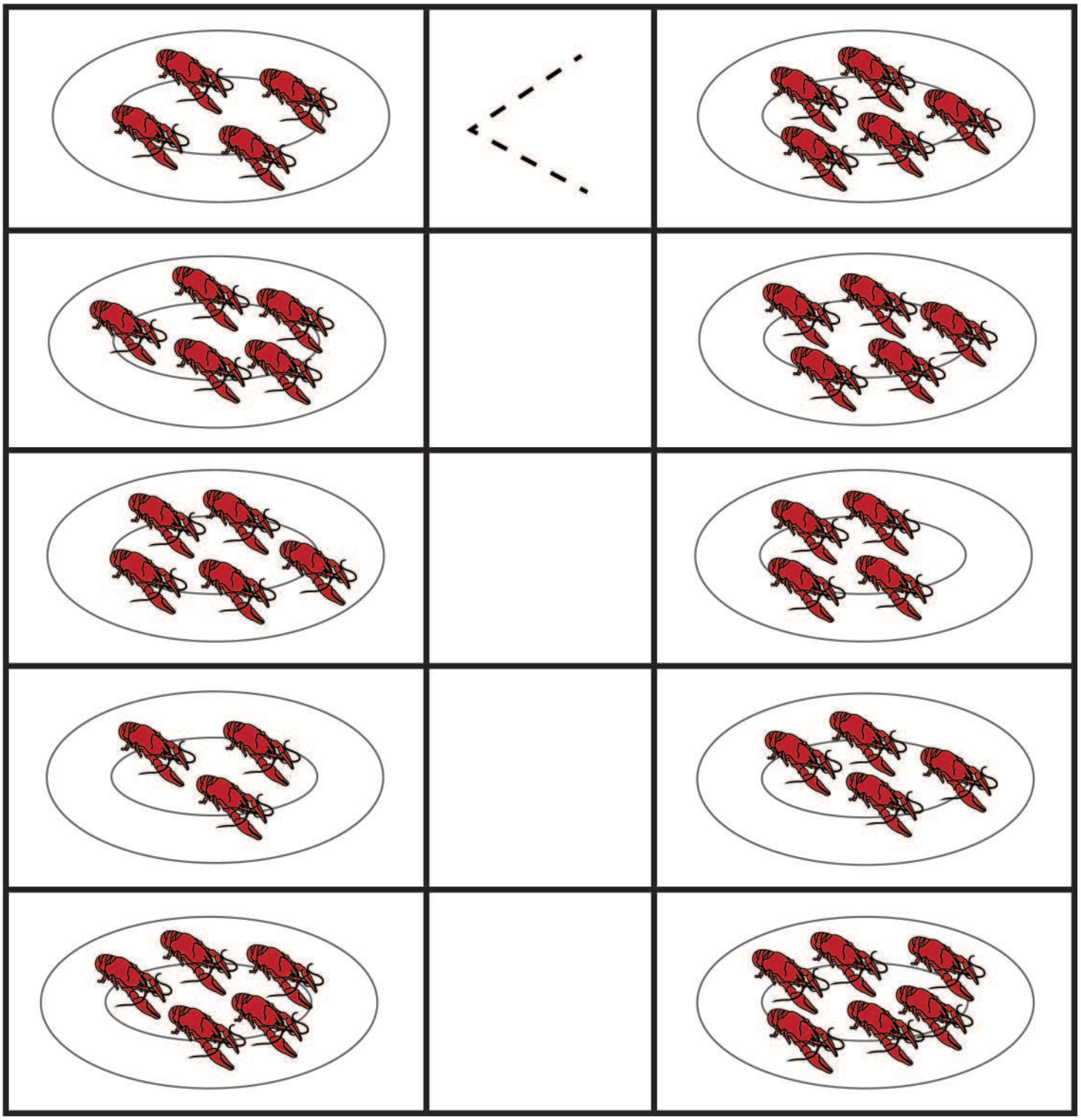

Greater Than or Less Than?

It's time to serve the crawfish boil! Count the crawfish on each plate, and mark how the plate on the left compares to the plate on the right. Use the symbols for more math practice.

Is the first group **Greater Than >, Less Than <, or Equal To =** the next group?

education.com

Copyright © 2014 Education.com LLC All Rights Reserved
More worksheets at www.education.com/worksheets

Count the Slices

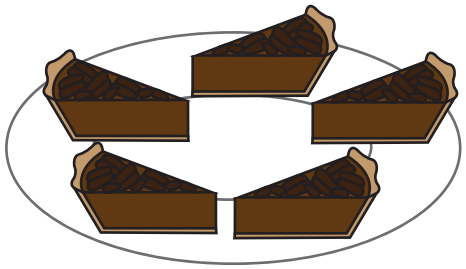

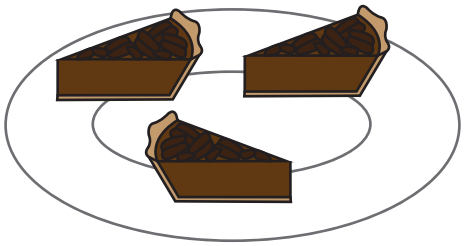

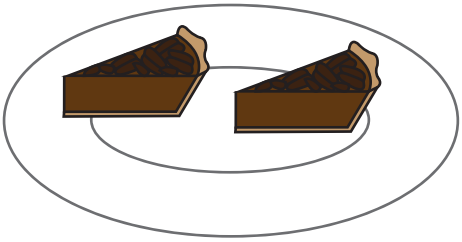

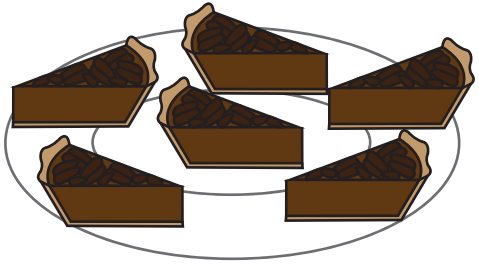

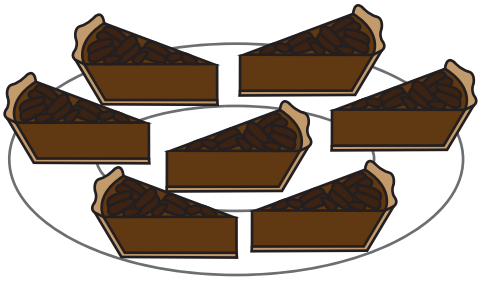

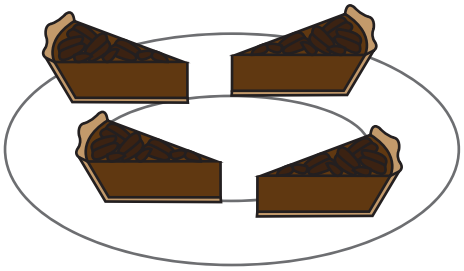

Greater Than or Less Than?

It's time for a little pecan pie! Count the slices of pie on each plate. Is the first group greater than or less than the second group? Draw in the greater than or less than symbol to show your answer.

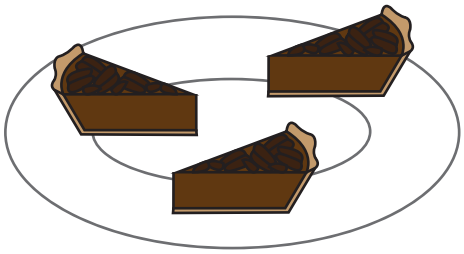

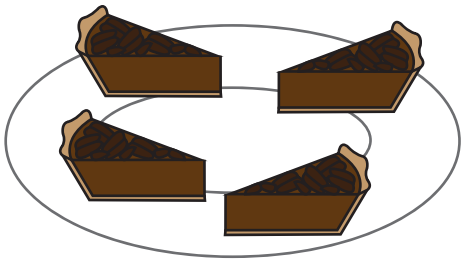

Bonus:
After drawing in the correct symbol, write a sentence using the phrase *less than*.

_____

_____

education.com

Copyright © 2014 Education.com LLC All Rights Reserved
More worksheets at www.education.com/worksheets

Fireflies

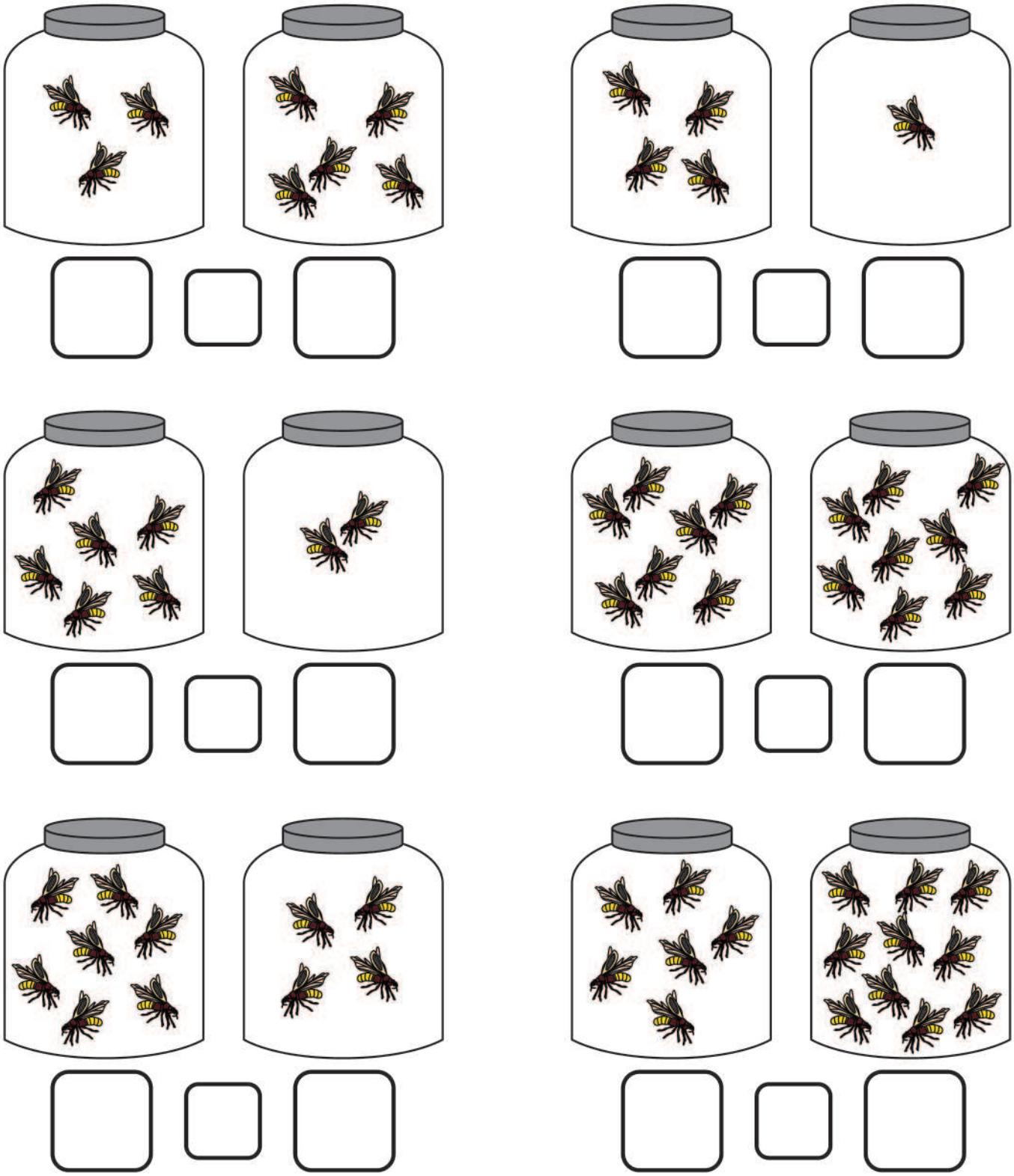

Count the fireflies in each jar. Write the number in the box below each jar.

Write < or > to show which jar has more fireflies.

< means **less than**
> means **greater than**

education.com

Copyright © 2014 Education.com LLC All Rights Reserved
More worksheets at www.education.com/worksheets

Praying Mantises

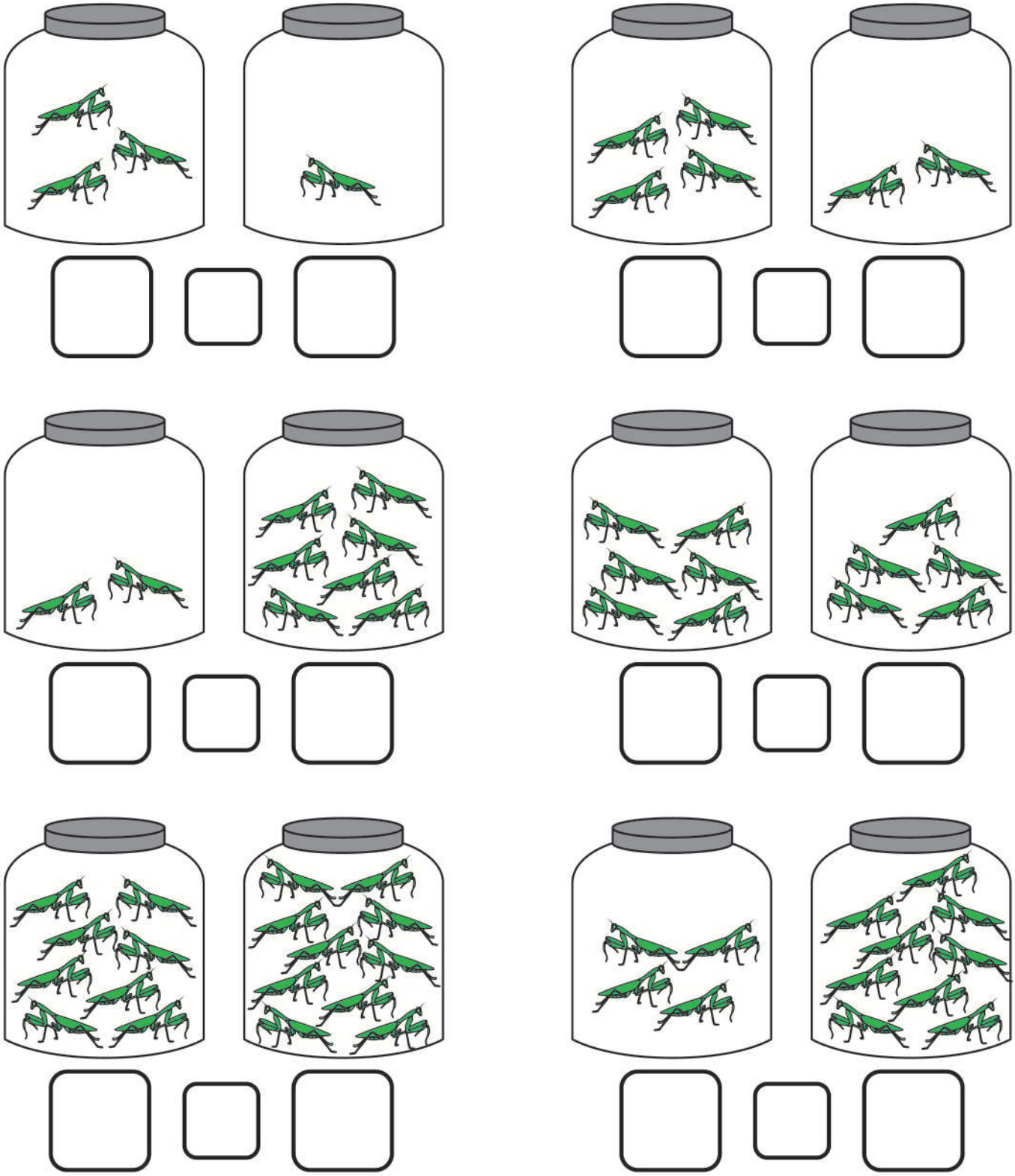

Count the praying mantises in each jar. Write the number in the box below each jar.

Write < or > to show which jar has more praying mantises.

< means **less than**
> means **greater than**

education.com

Copyright © 2014 Education.com LLC All Rights Reserved
More worksheets at www.education.com/worksheets

Butterflies

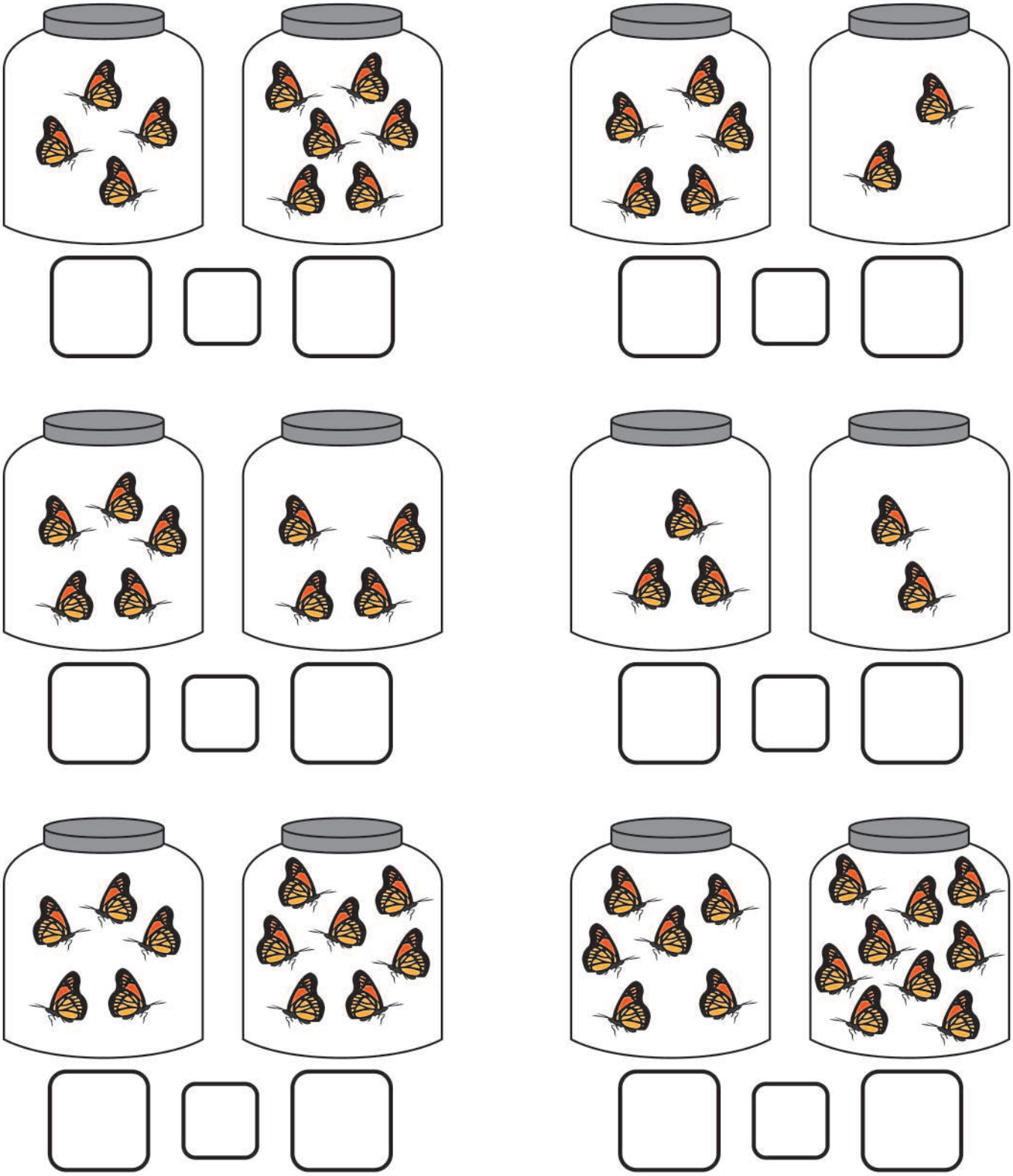

Count the butterflies in each jar. Write the number in the box below each jar.

Write < or > to show which jar has more butterflies.

< means **less than**
> means **greater than**

education.com

Copyright © 2014 Education.com LLC All Rights Reserved
More worksheets at www.education.com/worksheets

Great job!

_____

is an Education.com math superstar

education.com